Name_____ Date _____

Measuring Area

Independent Practice – Answer Key

1 Draw a rectangle with an area of 8 square units.

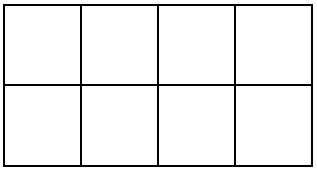

Answers vary, but should show a rectangle with 8 squares. Possible answer:

2 Which shape has the greatest area?

A.

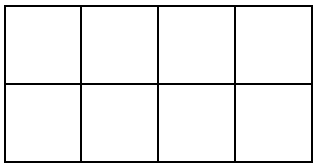

B.

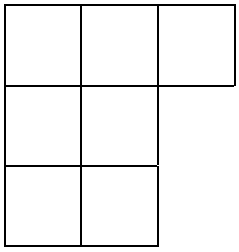

C.

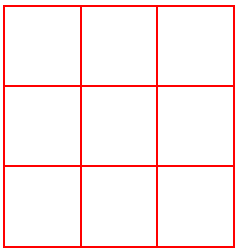

© Cosenza & Associates, LLC. All rights reserved.

Name_____ Date _____

3

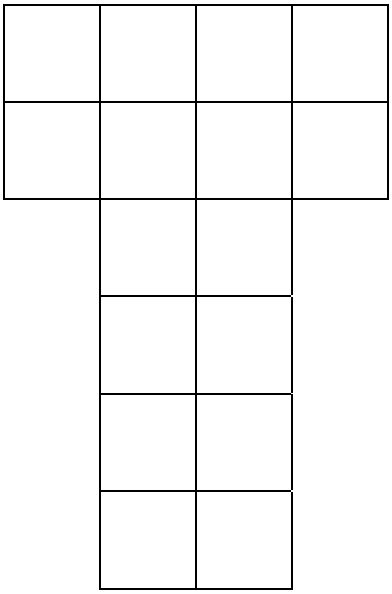

Julie covered this shape with her color tiles. What is the area of this shape?

16 square units

© Cosenza & Associates, LLC. All rights reserved.

Name_____ Date _____

4 The area of Sylvia's puppy's blanket is 15 square units.
Which shape has the same area?

A.

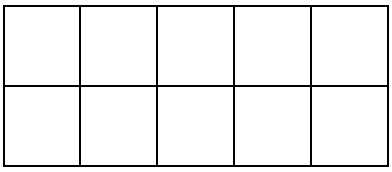

B.

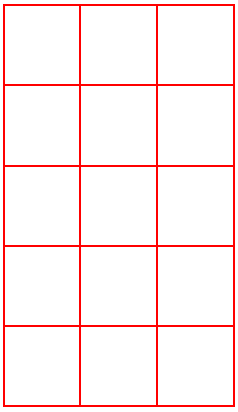

C.

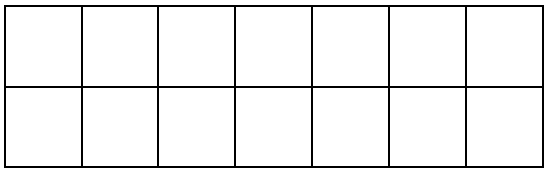

D.

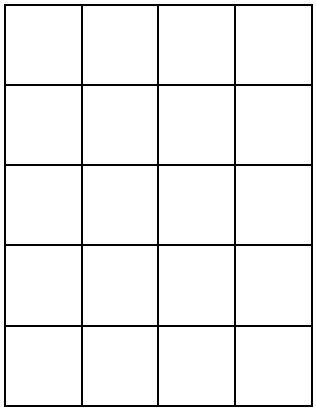

© Cosenza & Associates, LLC. All rights reserved.

Name_____ Date _____

5 Draw a shape with an area of 10 square units.

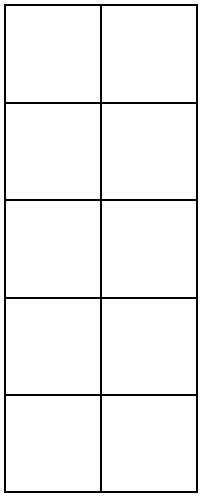

Answers vary, but should show a shape with 10 squares. Possible answer:

6 Draw a rectangle with an area of 12 square units.

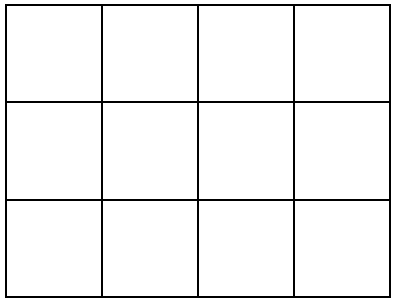

Answers vary, but should show a shape with 12 squares. Possible answer:

© Cosenza & Associates, LLC. All rights reserved.