Name _____ Date _____

Measuring Area

Explore – Answer Key

Determine the area of each rectangle. Write the area beside each rectangle.

1.

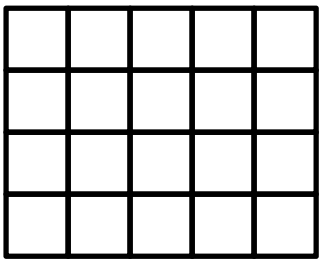

_____20_____ square units

2.

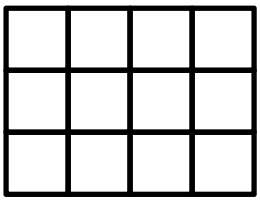

_____12_____ square units

3.

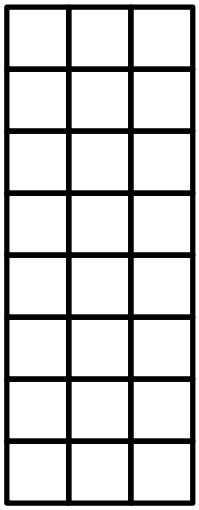

_____24_____ square units

© Cosenza & Associates, LLC. All rights reserved.

Name _____ Date _____

4.

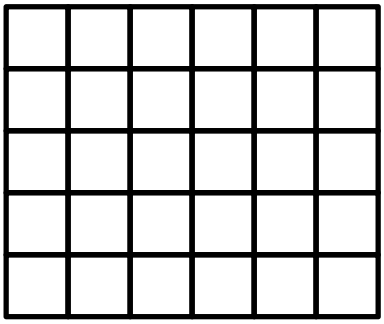

_____30_____ square units

5.

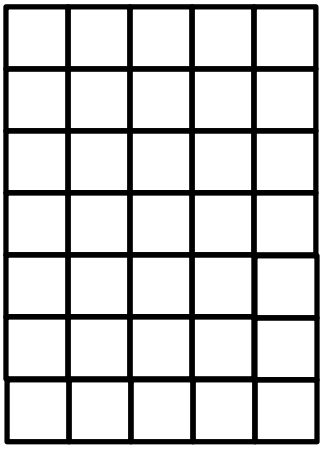

_____35_____ square units

6.

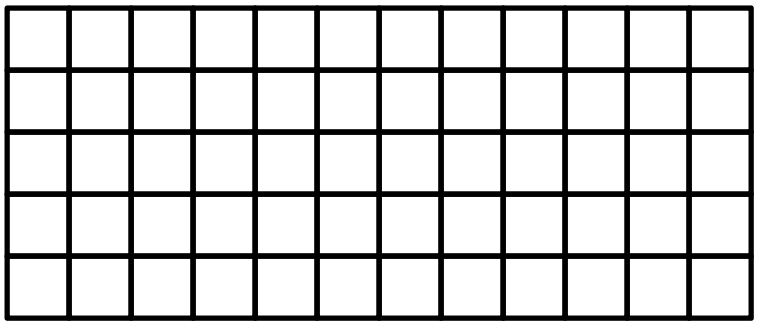

_____60_____ square units

© Cosenza & Associates, LLC. All rights reserved.