Name _____ Date _____

Measuring Area

Explore – Activity Sheet

Determine the area of each rectangle. Write the area beside each rectangle.

1.

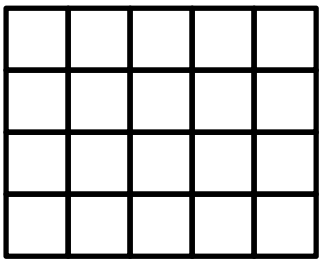

_____ square units

2.

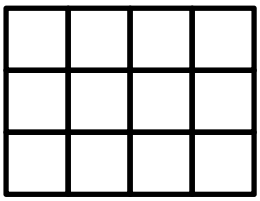

_____ square units

3.

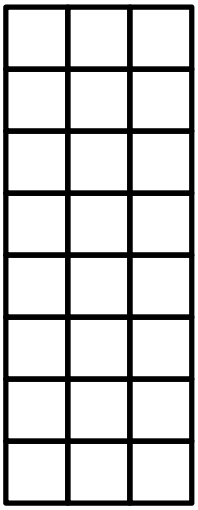

_____ square units

© Cosenza & Associates, LLC. All rights reserved.

Name _____ Date _____

4.

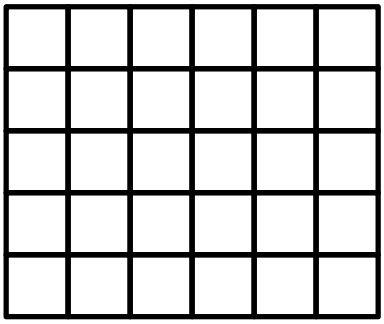

_____ square units

5.

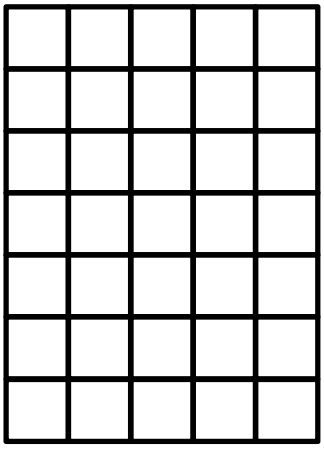

_____ square units

6.

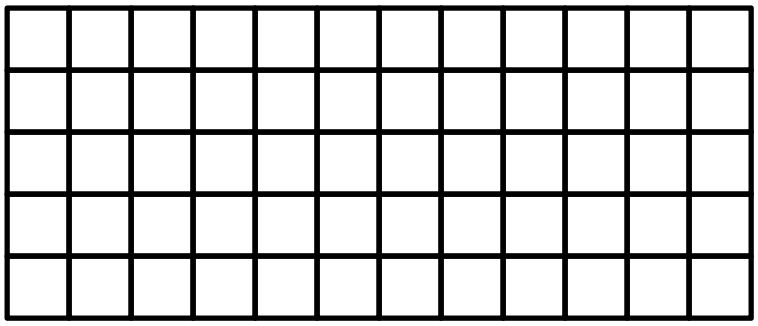

_____ square units

© Cosenza & Associates, LLC. All rights reserved.