Name_____ Date _____

Measuring Area

Engage – Answer Key

Use your color tiles to find the area of each rectangle. Write the area beside each rectangle.

1.

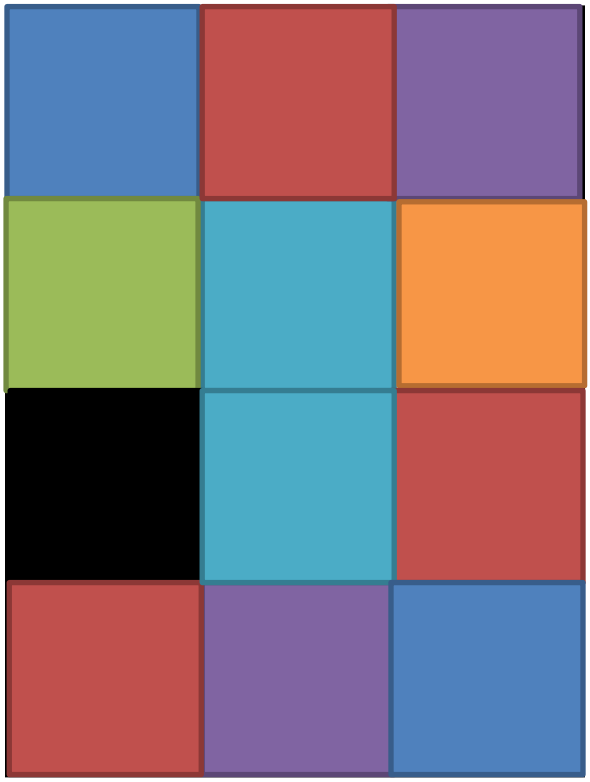

___12___ Color tiles

2.

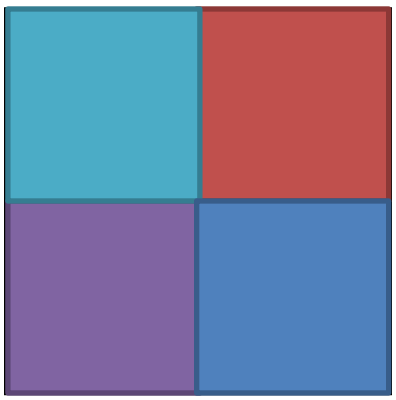

___4___ Color tiles

© Cosenza & Associates, LLC. All rights reserved.

Name_____ Date _____

3.

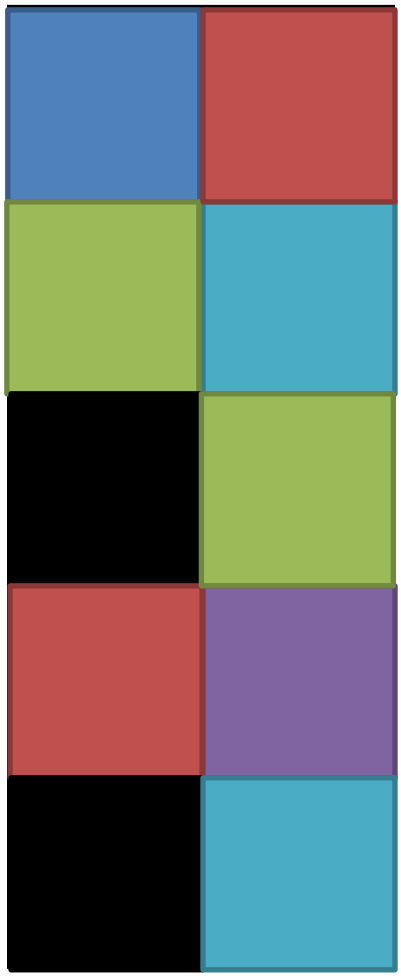

___10___ Color tiles

4.

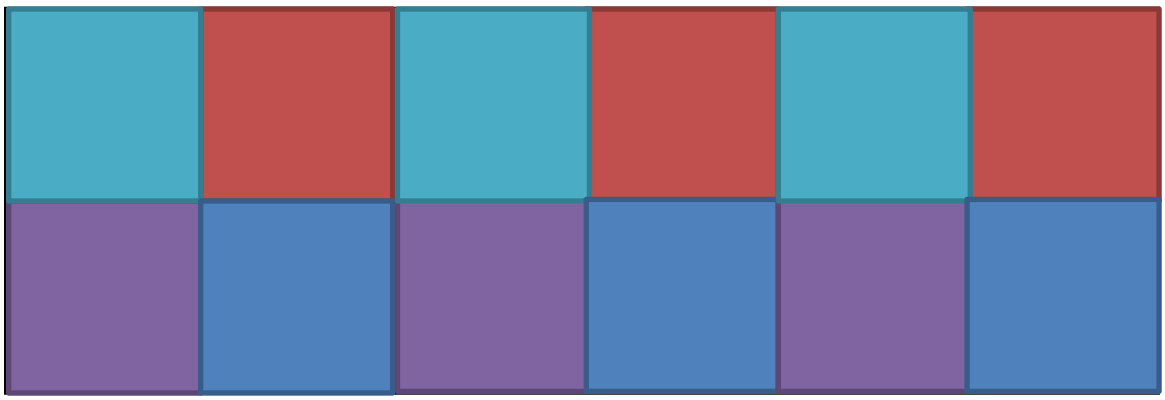

___12___ Color tiles

© Cosenza & Associates, LLC. All rights reserved.