Name _____ Date _____

Measuring Area

Elaborate – Answer Key

Solve each problem.

1.

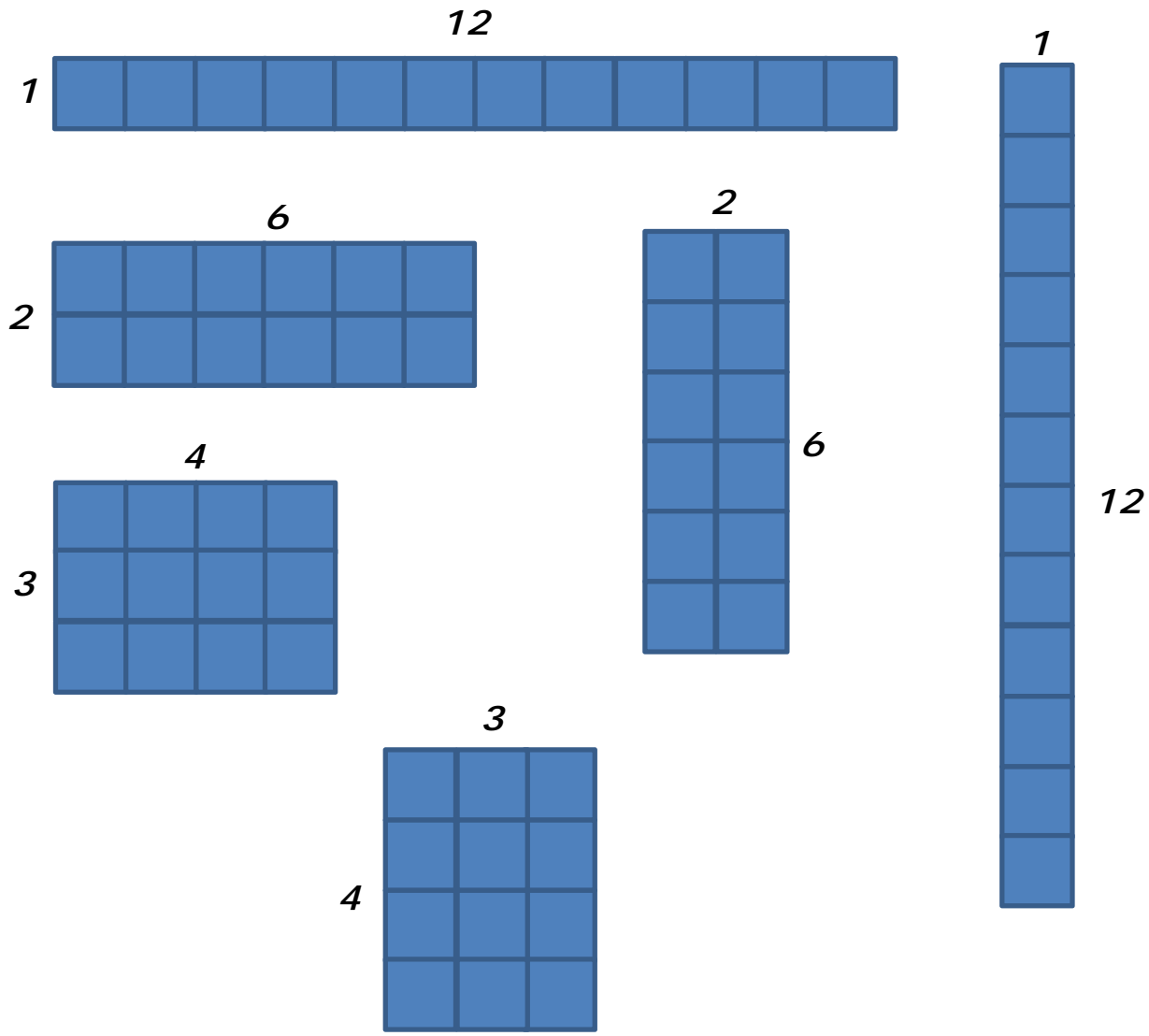

Use 12 color tiles. Create as many different rectangles as you can with the 12 tiles. Draw each one and label the side lengths.

© Cosenza & Associates, LLC. All rights reserved.

Name _____ Date _____

2.

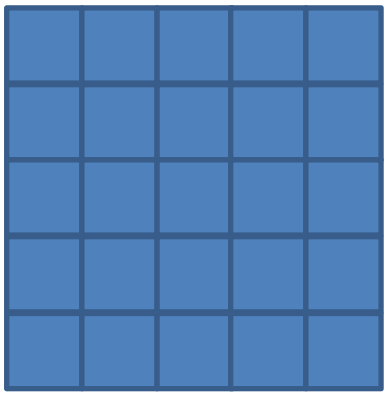

Jacob is tiling a hallway. The hall is 5 units long and 5 units wide. Use color tiles to build a model of the floor. What is the area?

Area: __25__ square units

3.

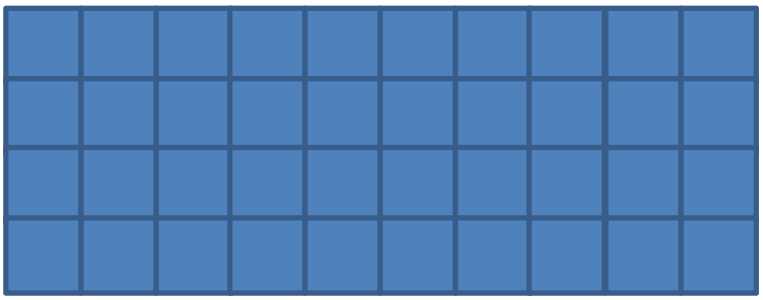

Sylvia's dog needs a play area in the back yard. Sylvia's dad marked off an area that was 10 units long by 4 units wide. Draw and find the area.

Area: __40__ square units

© Cosenza & Associates, LLC. All rights reserved.