Name_____Date_____

Fraction Circles

Directions: Use the fraction circles below to solve the problem.

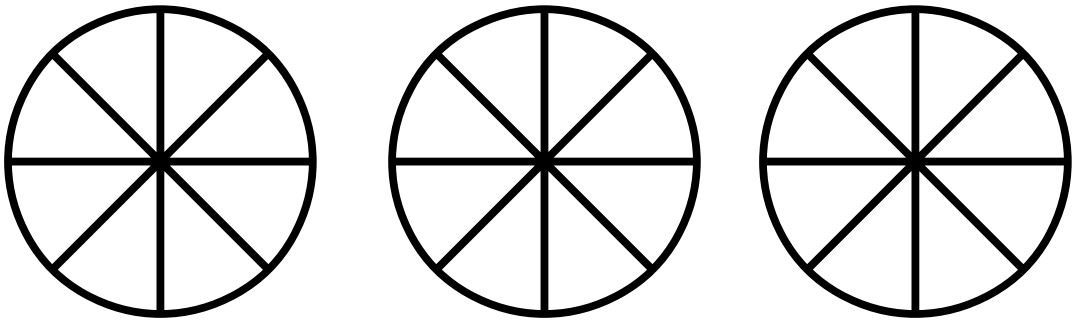

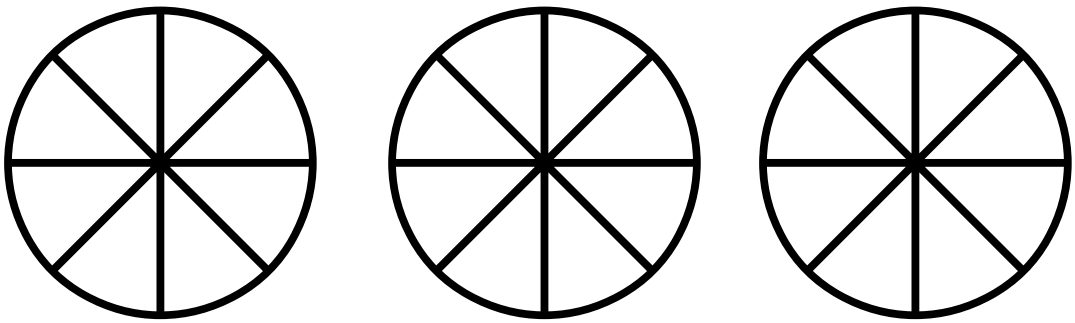

Jamie and Carson bought a pizza for dinner. The pizza was cut into eight slices. Carson ate three slices of pizza and Jamie ate 2 slices of pizza. What fraction of the pizza was left?

Write an equation to match the problem situation.

_____

© Cosenza & Associates, LLC. All rights reserved.