Name_____ Date _____

Recognizing Symmetry

Independent Practice Answer Key

In questions 1-5, circle YES or NO to answer:

Is the line shown a line of symmetry?

1. 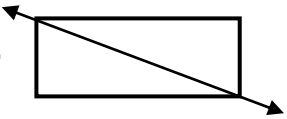

Yes **No**

2. 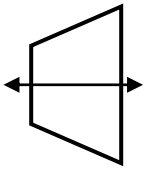

Yes No

3. 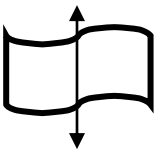

Yes **No**

4. 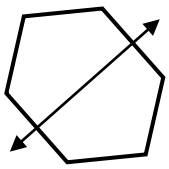

Yes No

5. 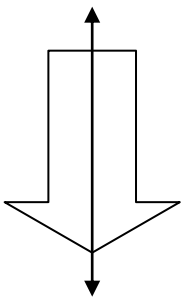

Yes No

© Cosenza & Associates, LLC. All rights reserved.

Name_____ Date _____

In questions 6-8, Circle the object or objects in the set that have a line of symmetry drawn correctly.

6.

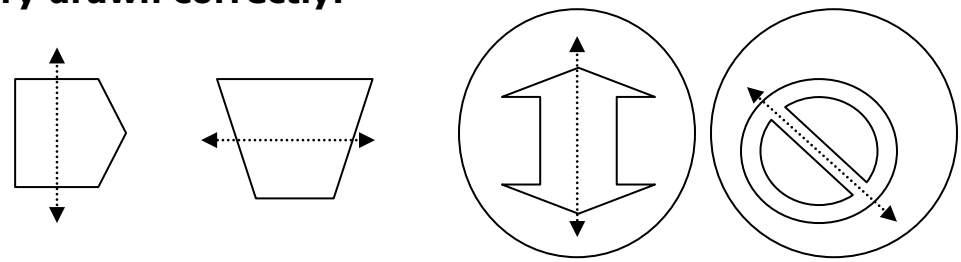

7.

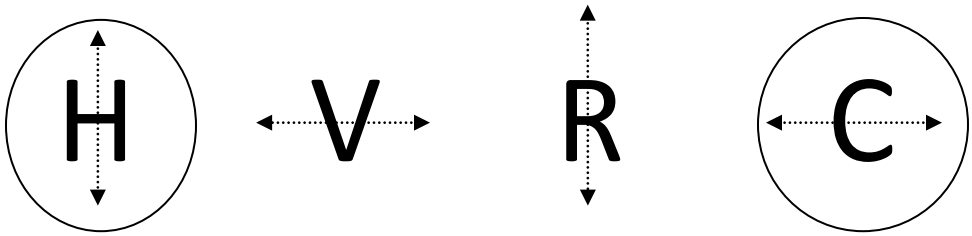

8.

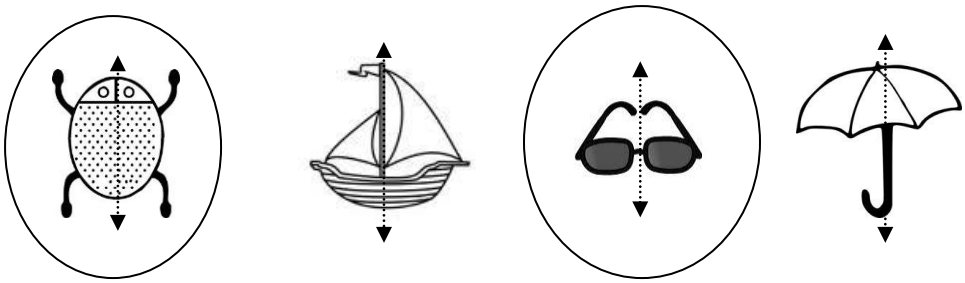

In questions 9 – 12, draw <u>all</u> the lines of symmetry for each figure.

9.

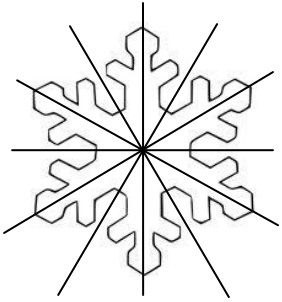

10.

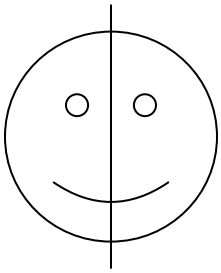

11.

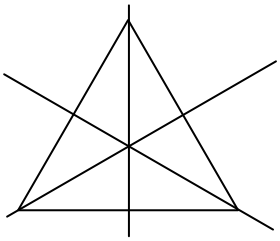

12.

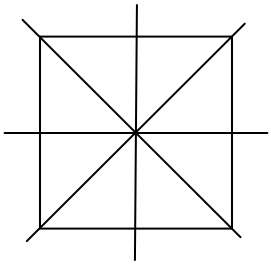

© Cosenza & Associates, LLC. All rights reserved.

Name_____ Date _____

In questions 13 – 15, identify how many lines of symmetry each figure has.

13. 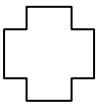 **A. 4** B. 3 C. 2 D. 0

---

14. 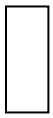 A. 4 B. 3 **C. 2** D. 0

---

15. 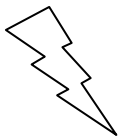 A. 4 B. 3 C. 2 **D. 0**

© Cosenza & Associates, LLC. All rights reserved.