Name_____ Date _____

Recognizing Symmetry

Independent Practice

In questions 1-5, circle YES or NO to answer:

Is the line shown a line of symmetry?

1. 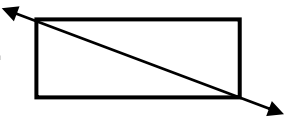

Yes No

2. 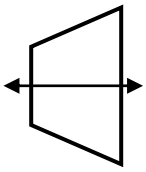

Yes No

3. 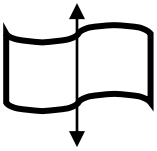

Yes No

4. 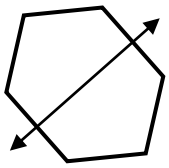

Yes No

5. 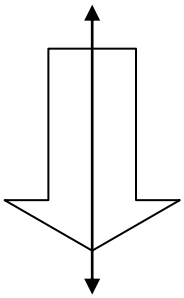

Yes No

© Cosenza & Associates, LLC. All rights reserved.

Name_____ Date _____

In questions 6-8, Circle the object or objects in the set that have a line of symmetry drawn correctly.

6. 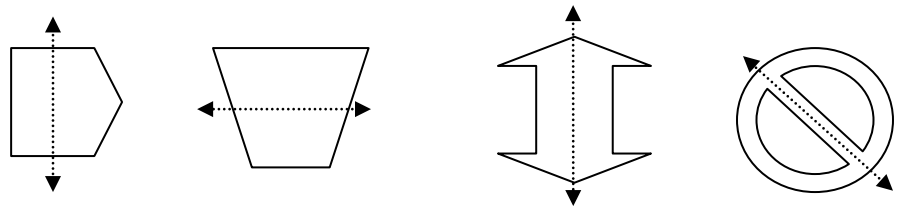

7. 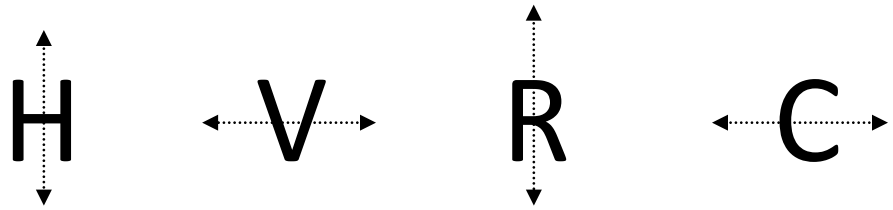

8. 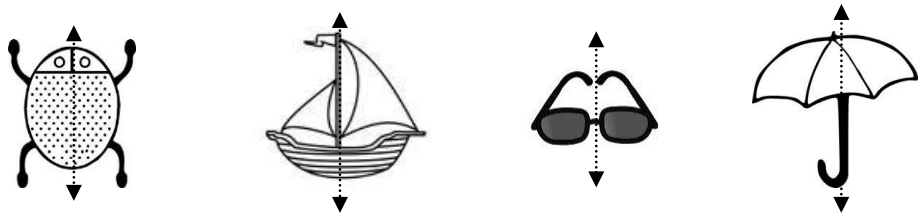

In questions 9 – 12, draw <u>all</u> the lines of symmetry for each figure.

9. 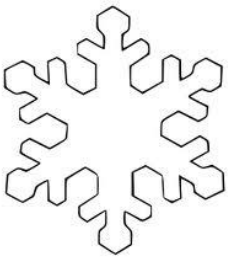

10. 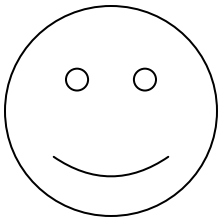

11. 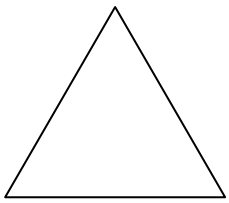

12. 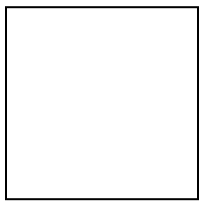

© Cosenza & Associates, LLC. All rights reserved.

Name_____ Date _____

In questions 13 – 15, identify how many lines of symmetry each figure has.

13. 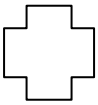 A. 4 B. 3 C. 2 D. 0

---

14. 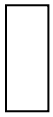 A. 4 B. 3 C. 2 D. 0

---

15. 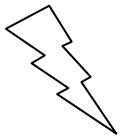 A. 4 B. 3 C. 2 D. 0

© Cosenza & Associates, LLC. All rights reserved.