Name_____ Date _____

Recognizing Symmetry

Explain Independent Practice Answer Key

In questions 1-5, circle YES or NO to answer:

Is the line shown a line of symmetry?

1. 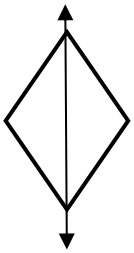

Yes No

2. 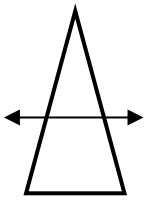

Yes No

3. 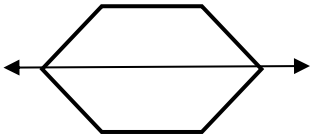

Yes No

4. 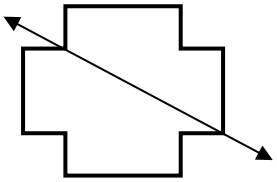

Yes No

5. 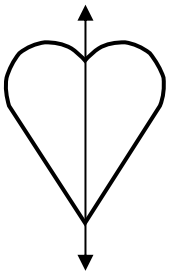

Yes No

© Cosenza & Associates, LLC. All rights reserved.

Name_____ Date _____

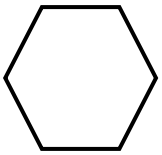

Figure A

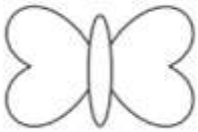

Figure B

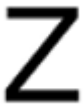

Figure C

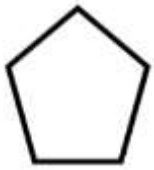

Figure D

Use the following shapes to answer questions 6 - 8.

6. Which of the shapes above do not have a line of symmetry?

   Figure C

7. Which of the shapes above have exactly 1 line of symmetry?

   Figure D

8. Which of the shapes above has more than 1 line of symmetry?

   Figures A and B

In questions 9 – 12, draw <u>all</u> the lines of symmetry for each figure.

9. 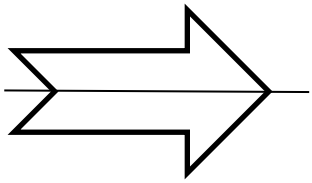

10. 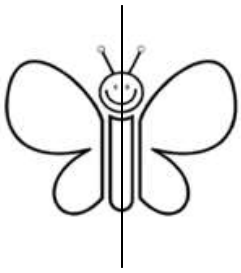

11. 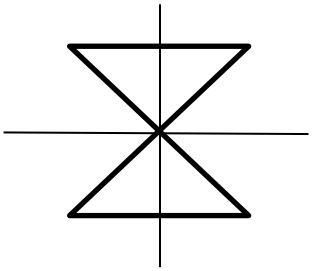

12. 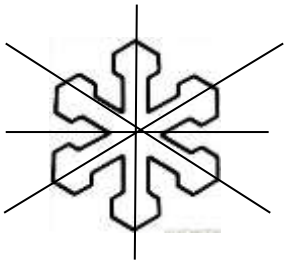

© Cosenza & Associates, LLC. All rights reserved.

Name_____ Date _____

In questions 13 – 15, identify how many lines of symmetry each figure has.

13. 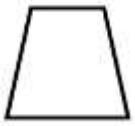 A. 3 B. 2 **C. 1** D. 0

---

14. K A. 4 B. 3 C. 2 **D. 0**

---

15. 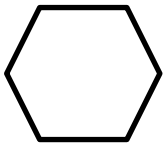 **A. 4** B. 3 C. 2 D. 0

© Cosenza & Associates, LLC. All rights reserved.